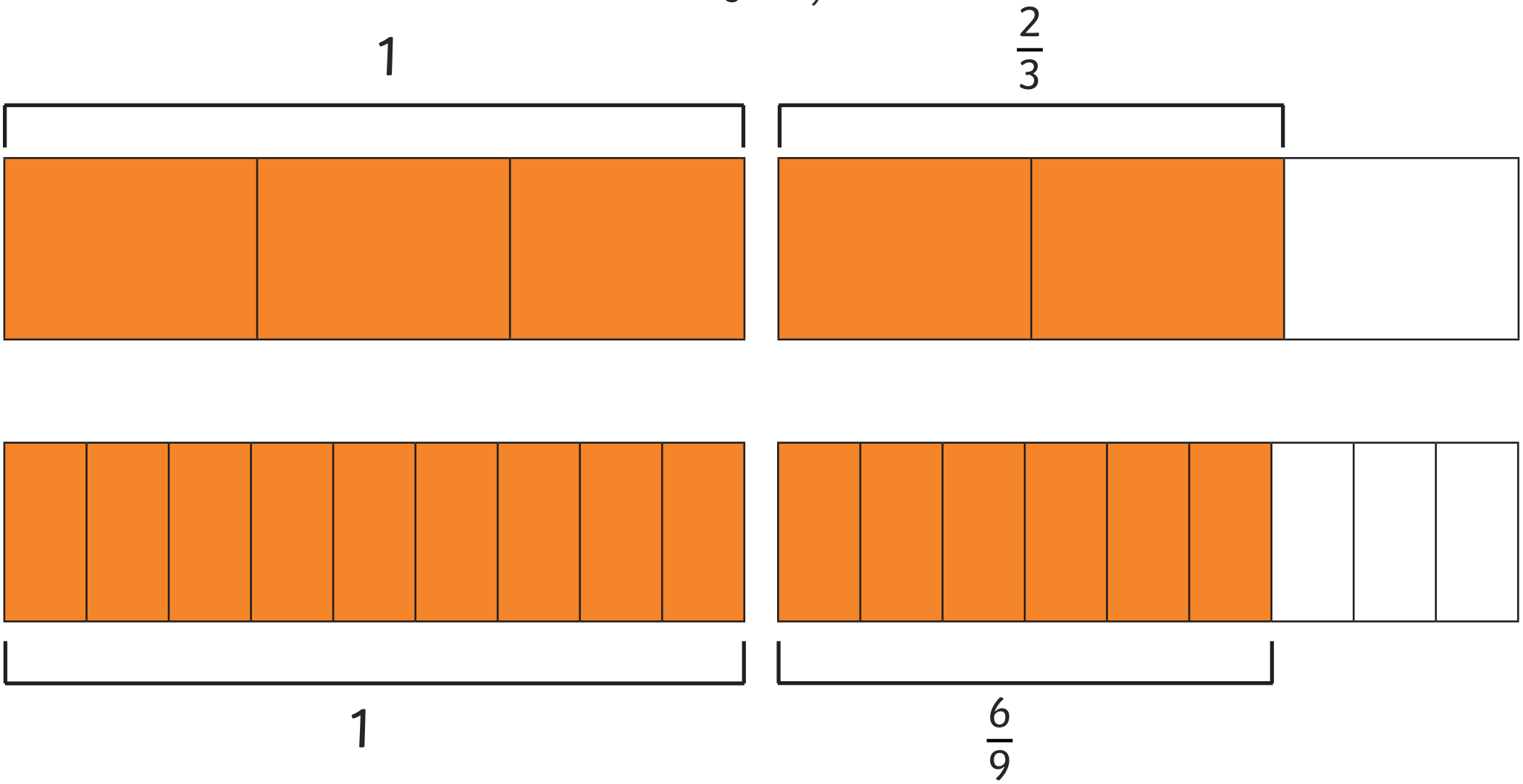

Diagram 1

Fraction Bars

$1\frac{2}{3} - \frac{8}{9}$

visit twinkl.com

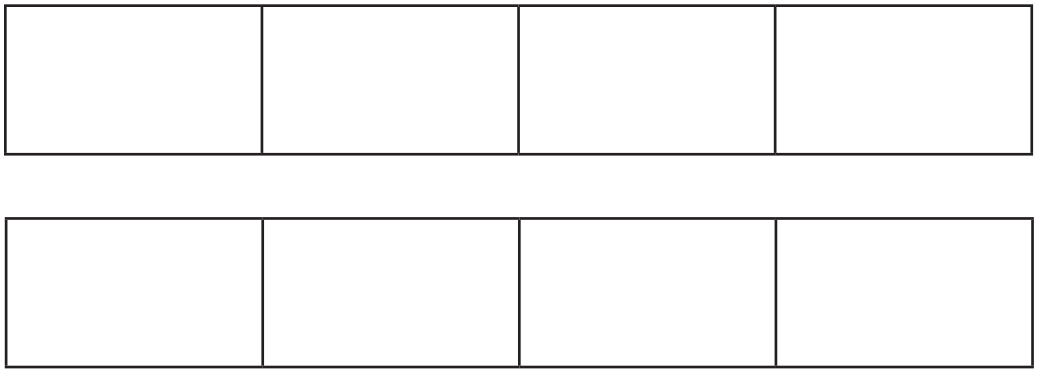

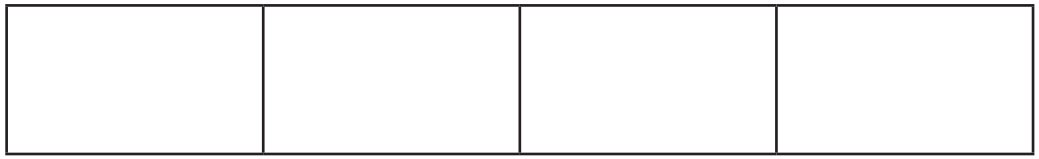

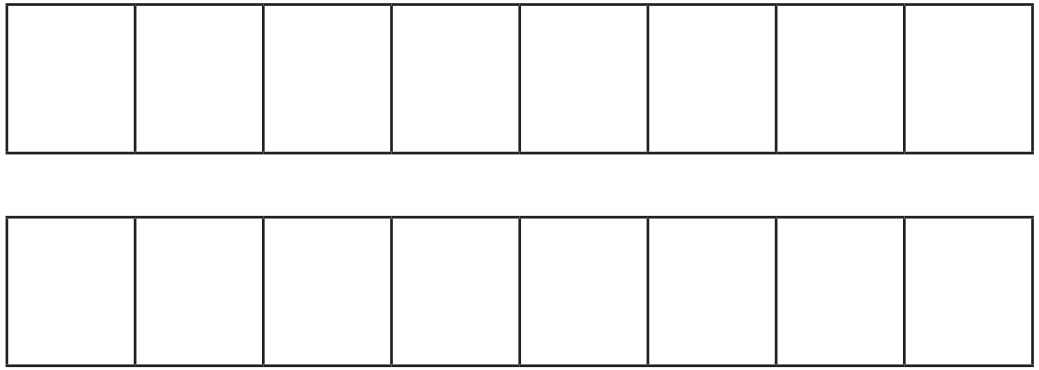

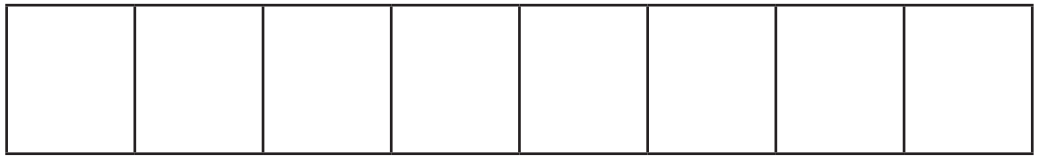

Diagram 2

Fraction Bars

$$2\frac{3}{4} - \frac{7}{8}$$

visit twinkl.com

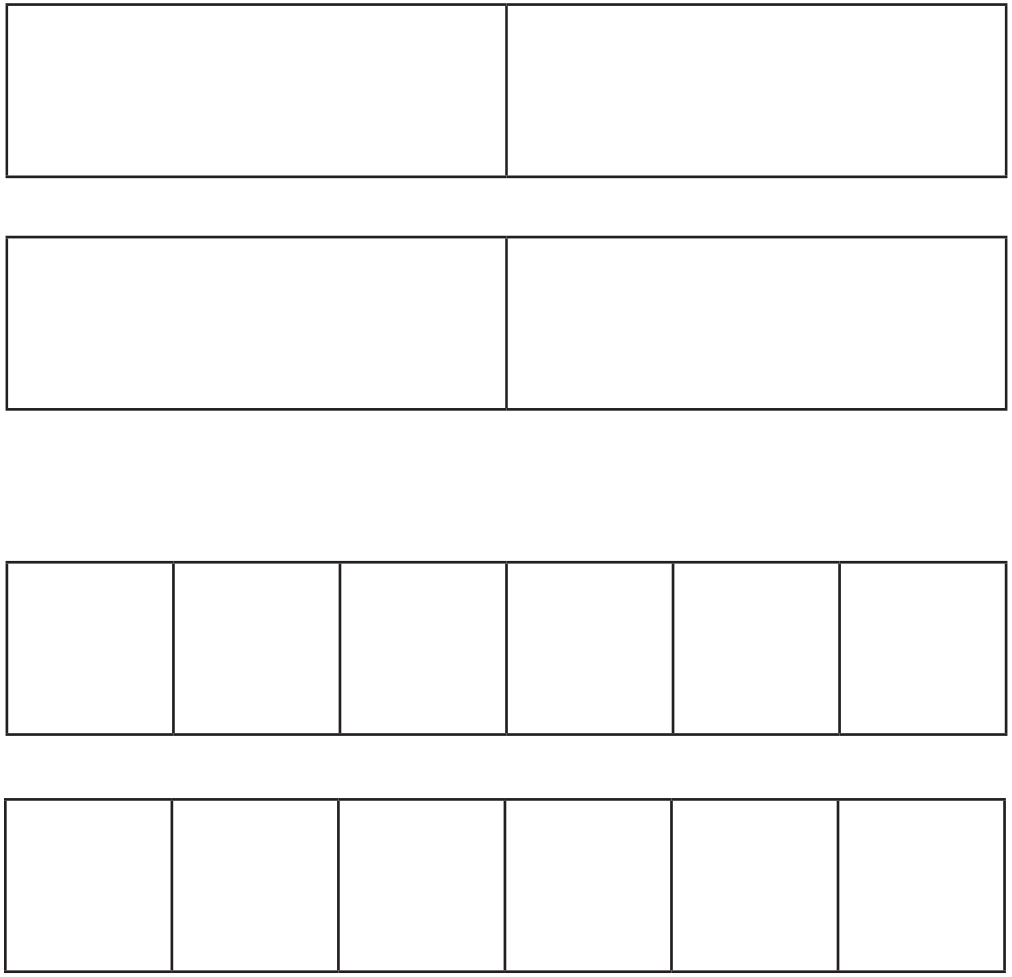

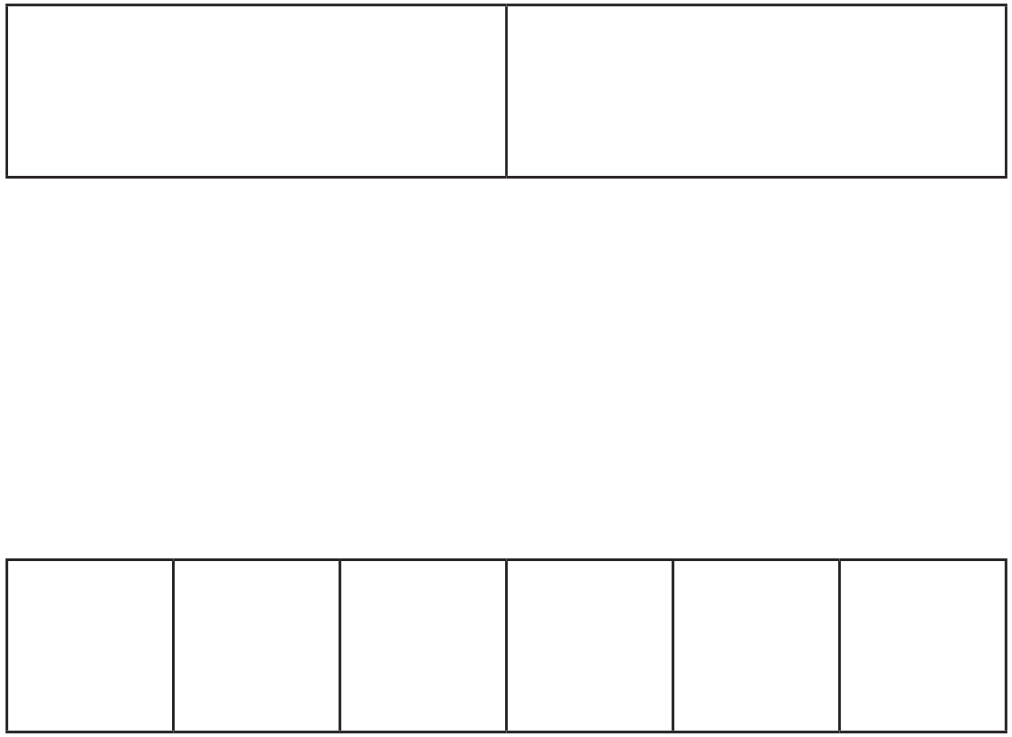

Diagram 3

Fraction Bars

$$2\frac{1}{2} - \frac{5}{6}$$

visit twinkl.com

Diagram 4

Fraction Bars

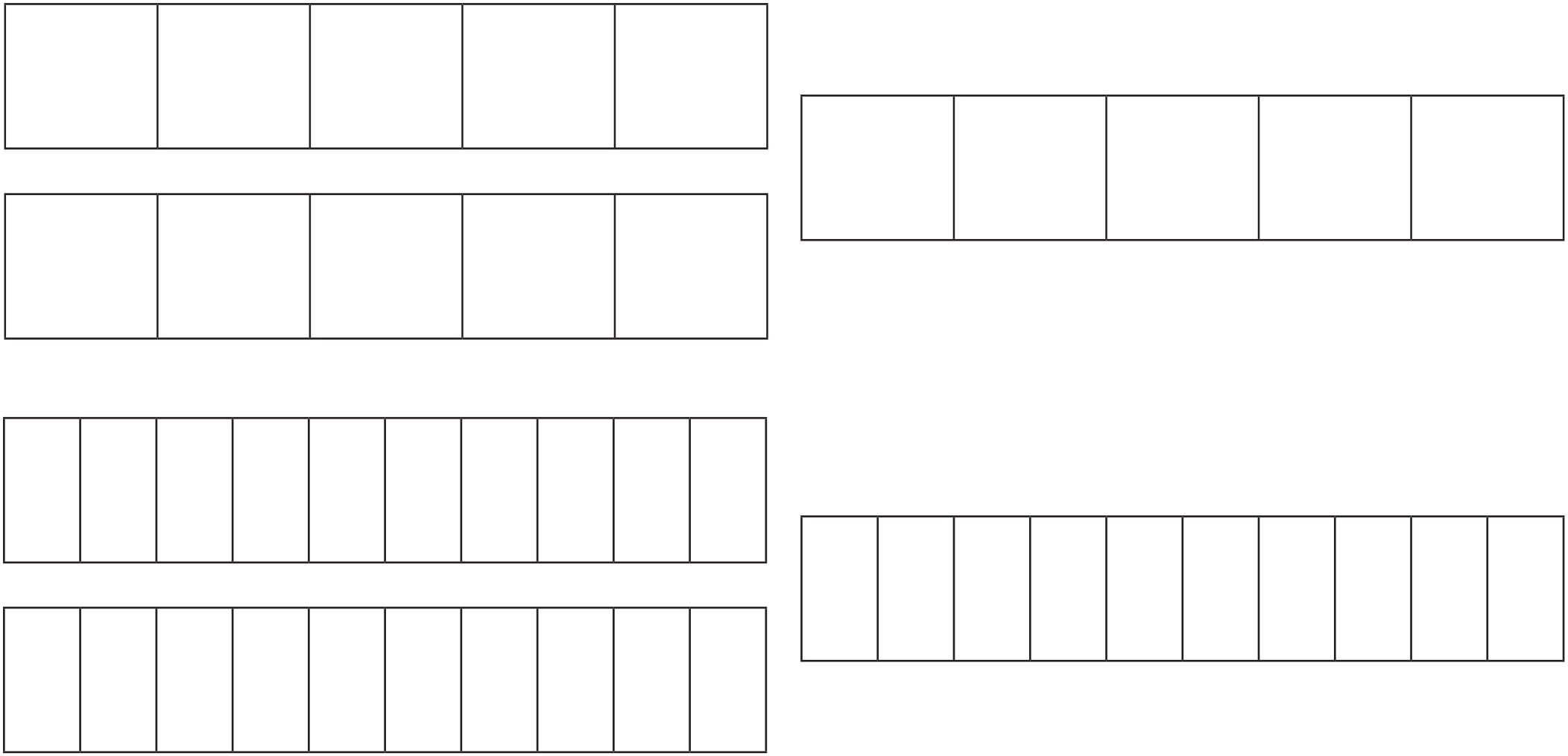

$$2\frac{1}{5} - \frac{7}{10}$$

visit twinkl.com